Worksheet 106

Complete the pattern of shapes –

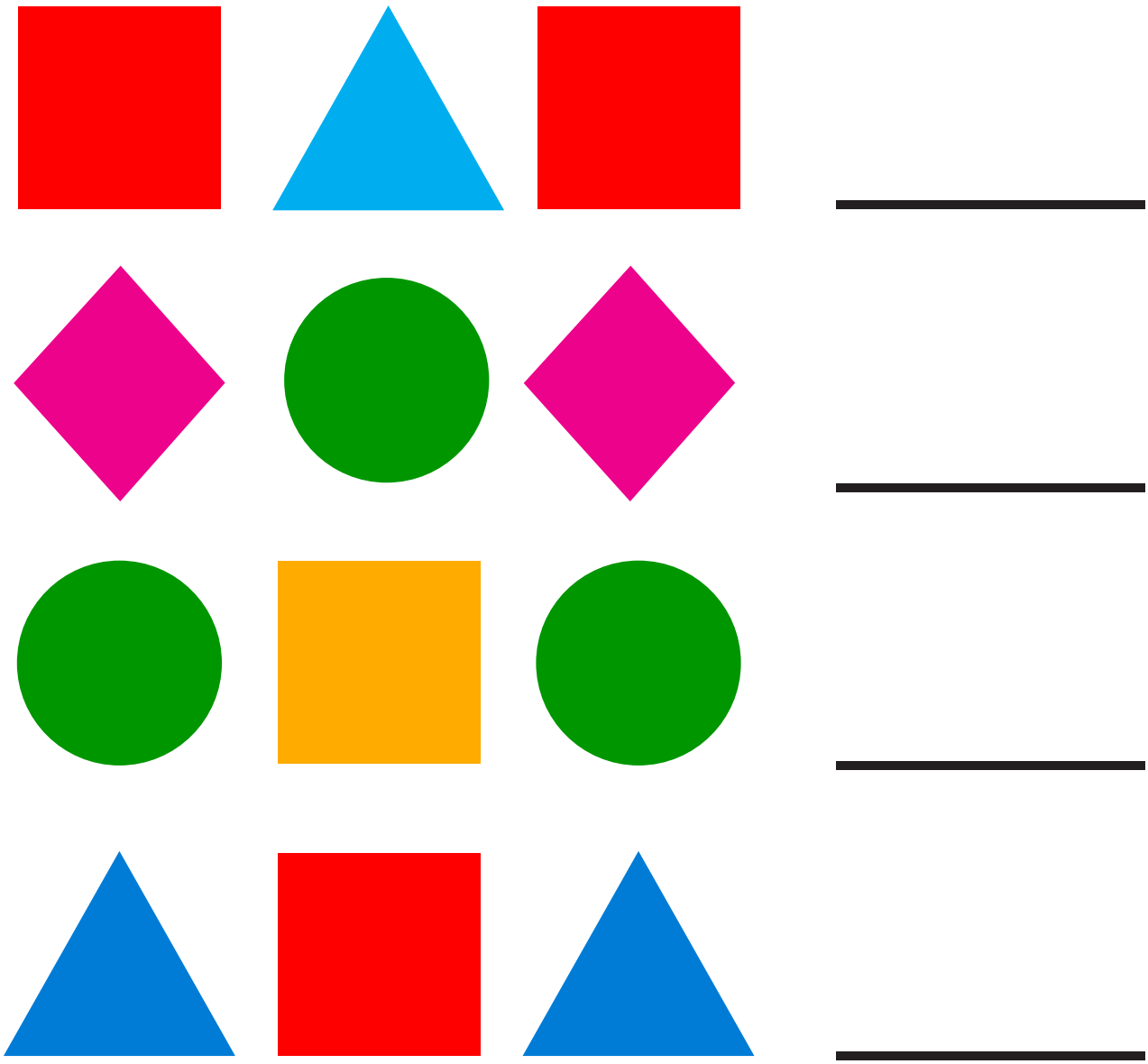

We have learnt - Developing an understanding of patterns of shapes and numbers