Worksheet 21

I. Let's count the objects and add them.

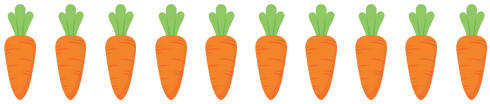	+	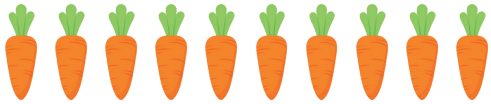	____
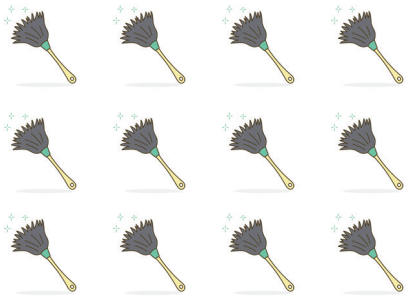	+	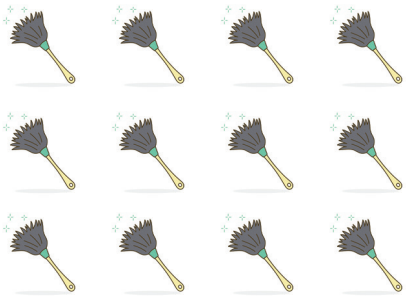	____
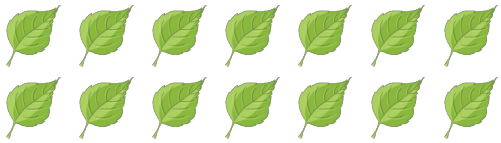	+	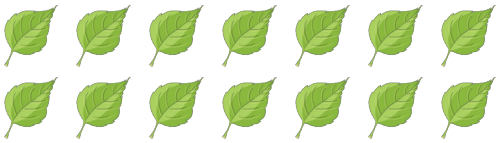	____
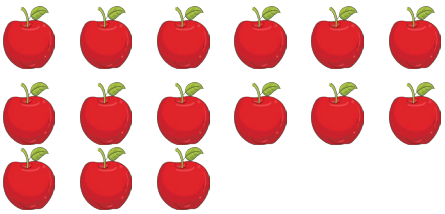	+	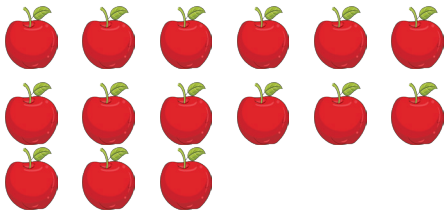	____
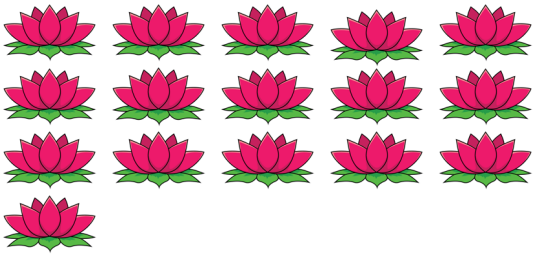	+	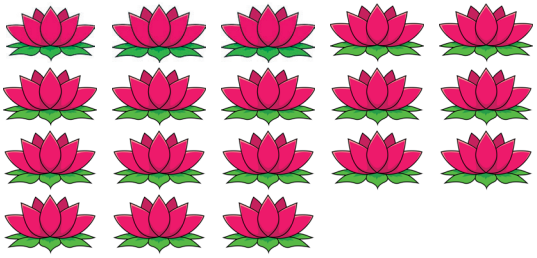	____

We have learnt - Recognize, read and write numbers from 21 to 50