Worksheet 33

I. Add the following coins and notes.

(a)	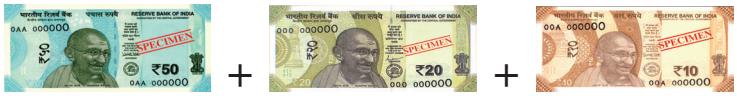	= _____
(b)	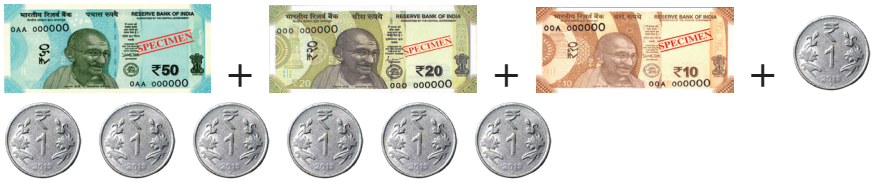	= _____
(c)	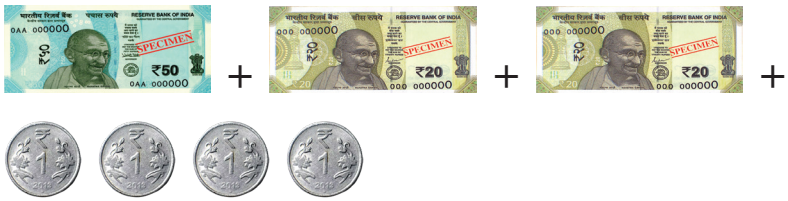	= _____
(d)	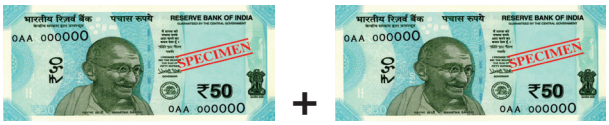	= _____

We have learnt- Recognize, read and write numbers from 51 to 100