Worksheet 34

I. Make a circle around the objects accroding to the given number.

(a)	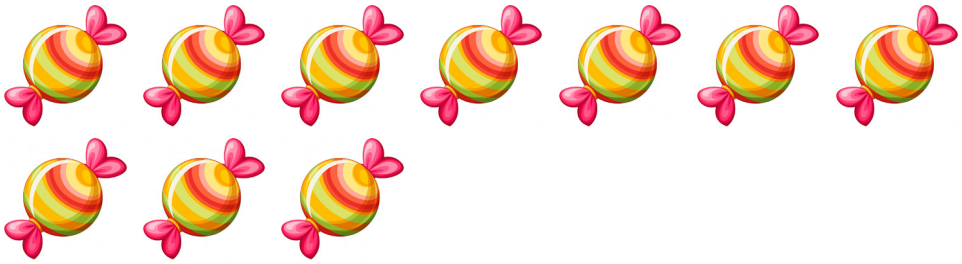	2
(b)	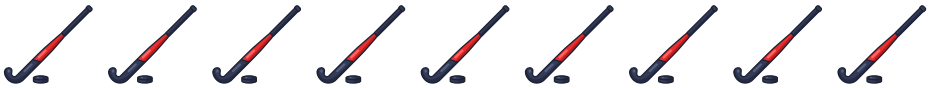	3
(c)	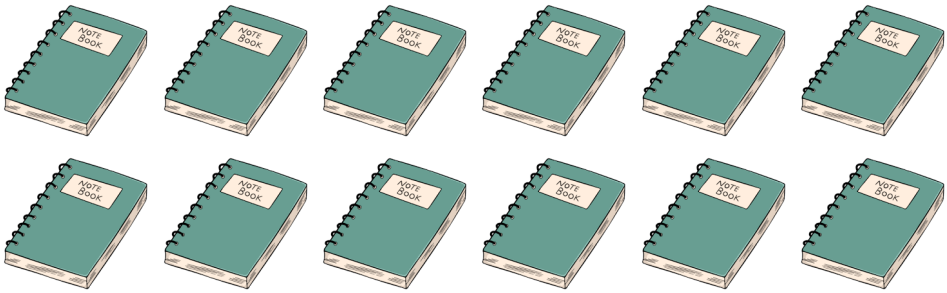	4
(d)	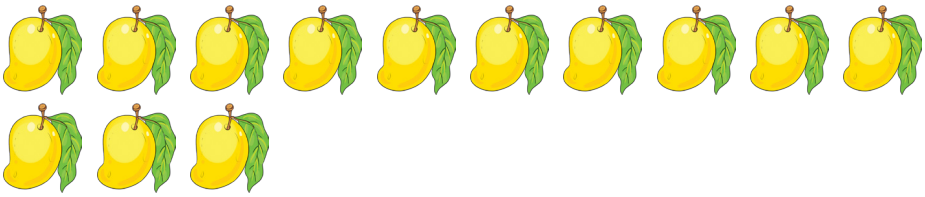	5
(e)	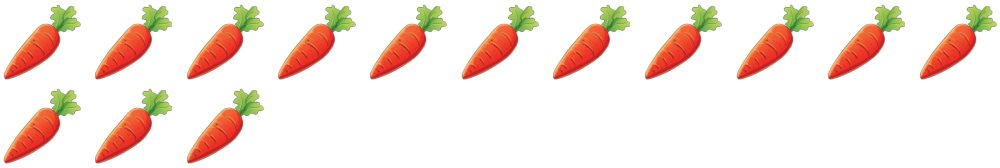	6

We have learnt- To count in groups