Worksheet 36

I. Count and make groups as mentioned.

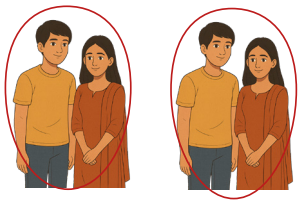	2 groups of 2 people each
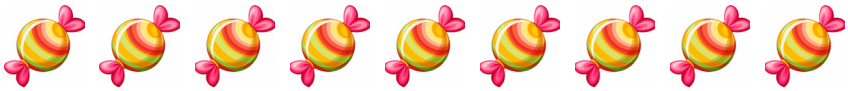	____ groups of 3 toffees each
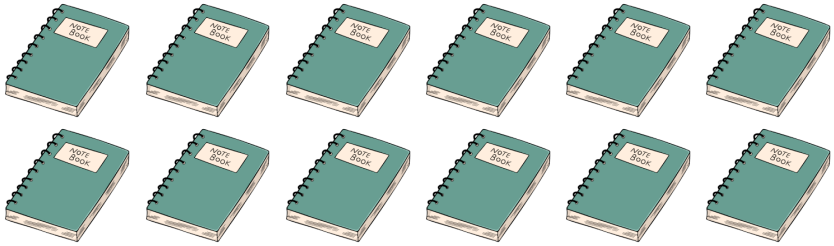	3 groups of ___ notebooks each
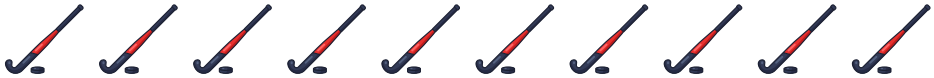	___ groups of 5 hockey each
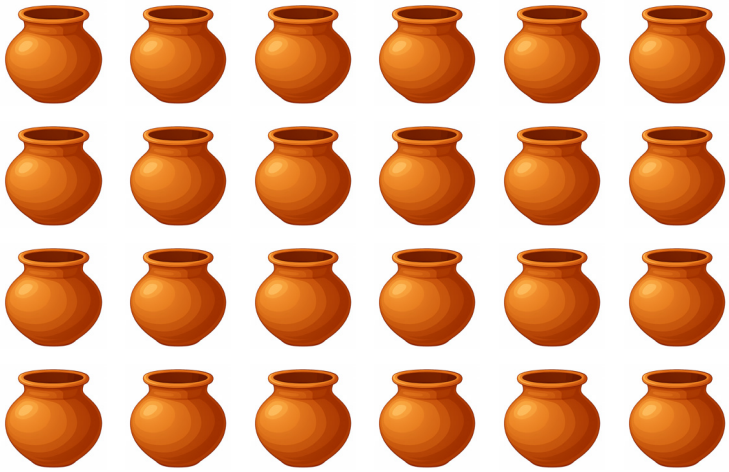	____ groups of 6 pots each

We have learnt- To count in groups