Worksheet 68

Let's read and learn.

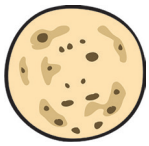	Whole portion	1 complete portion	1
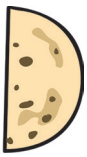	Half Portion	1 part out of two equal parts	1/2, one part over two
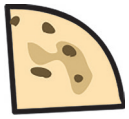	One quarter/ fourth	1 part out of four equal parts	1/4, one part over four

Answer the following questions on the basis of the above given information:-

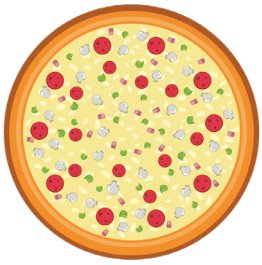

1

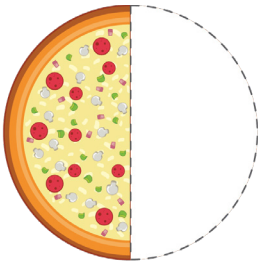

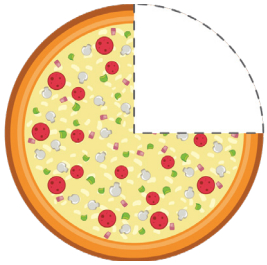

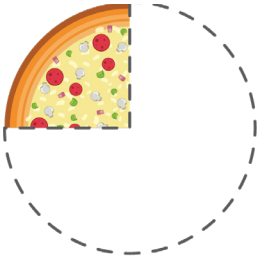

We have learnt - Making sense of division